Name: .....

Sample exam #2

1. Degree sequences

a) When do we say that a sequence of numbers can be realized by simple graph?

b) Using Havel–Hakimi-algorithm, decide if the following sequence can be realized by simple graph or not: $1, 1, 1, 2, 4, 5, 5, 5$.

2. Matchings

a)

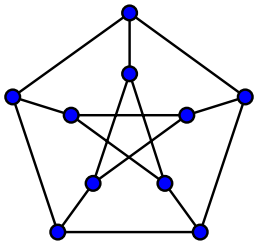

Find a perfect matching in the following graph:

b) What do we mean on Tutte blocking set?

c) State Tutte's theorem.

3. Vertex coloring

a) What do we mean on proper vertex coloring? What is the chromatic number of a graph?

b)

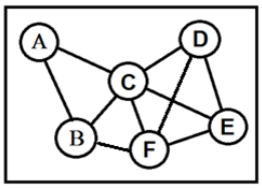

Color the vertices of the graph below by the greedy coloring algorithm, in the following order: A, B, C, D, E, F.

c) State the four color theorem.

d) What is the connection between the chromatic number of G and the parameter $\omega(G)$? Prove your answer.

4. Hamiltonian cycle, traveling salesman problem

a) What do we mean on Hamiltionian cycle?

b)

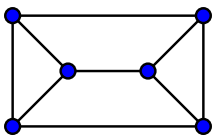

Give a Hamiltonian cycle in the following graph.

c) State Dirac's theorem.

d) Present the traveling salesman problem, and a 2-approximation algorithm for it (without proving its correctness).