Mire tanít a SET?

Bogya Norbert
nbogya@math.u-szeged.hu

Szegedi Tudományegyetem, Bolyai Intézet
Matematika Összeköt Egyesület

Medve Élménynap, 2019

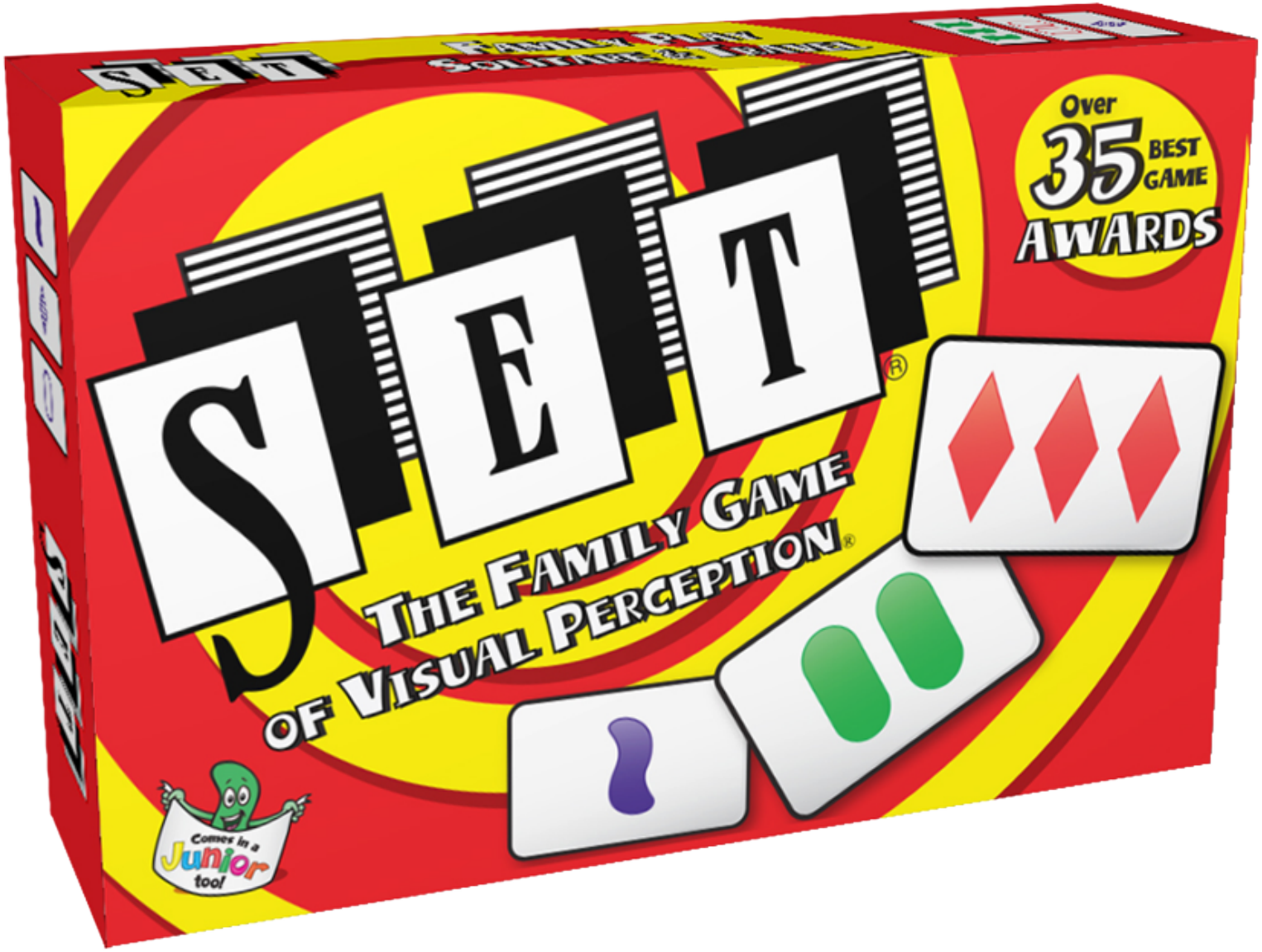
SET
Over 35 BEST GAME AWARDS
SET®
THE FAMILY GAME OF VISUAL PERCEPTION®
Comes in a Junior too!

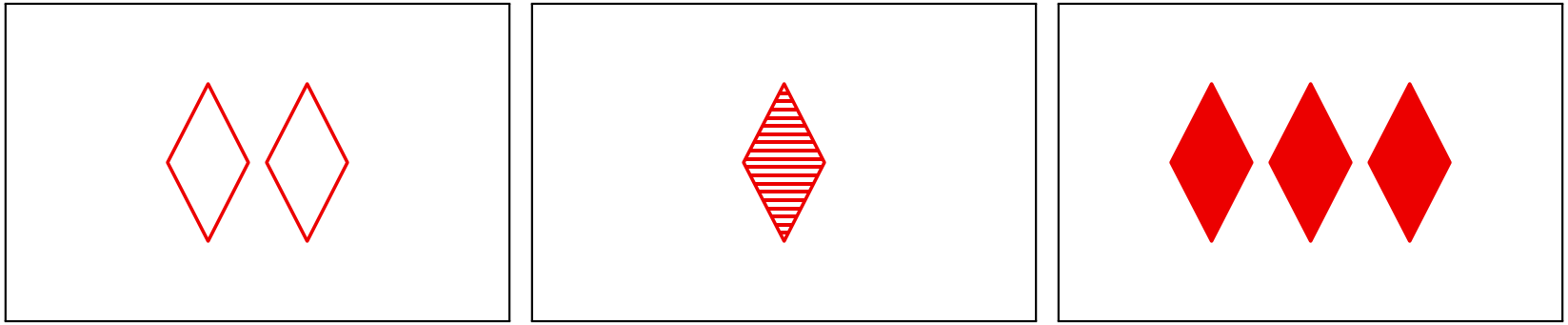

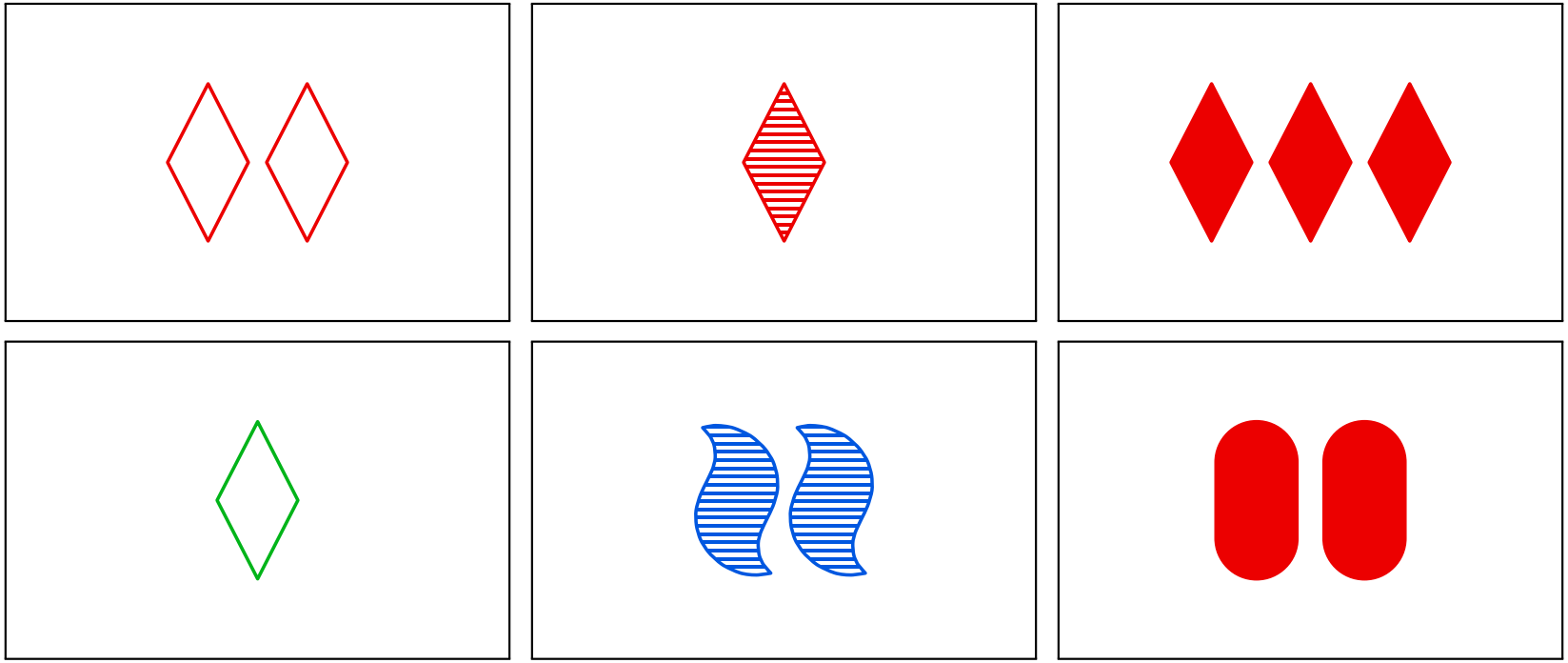

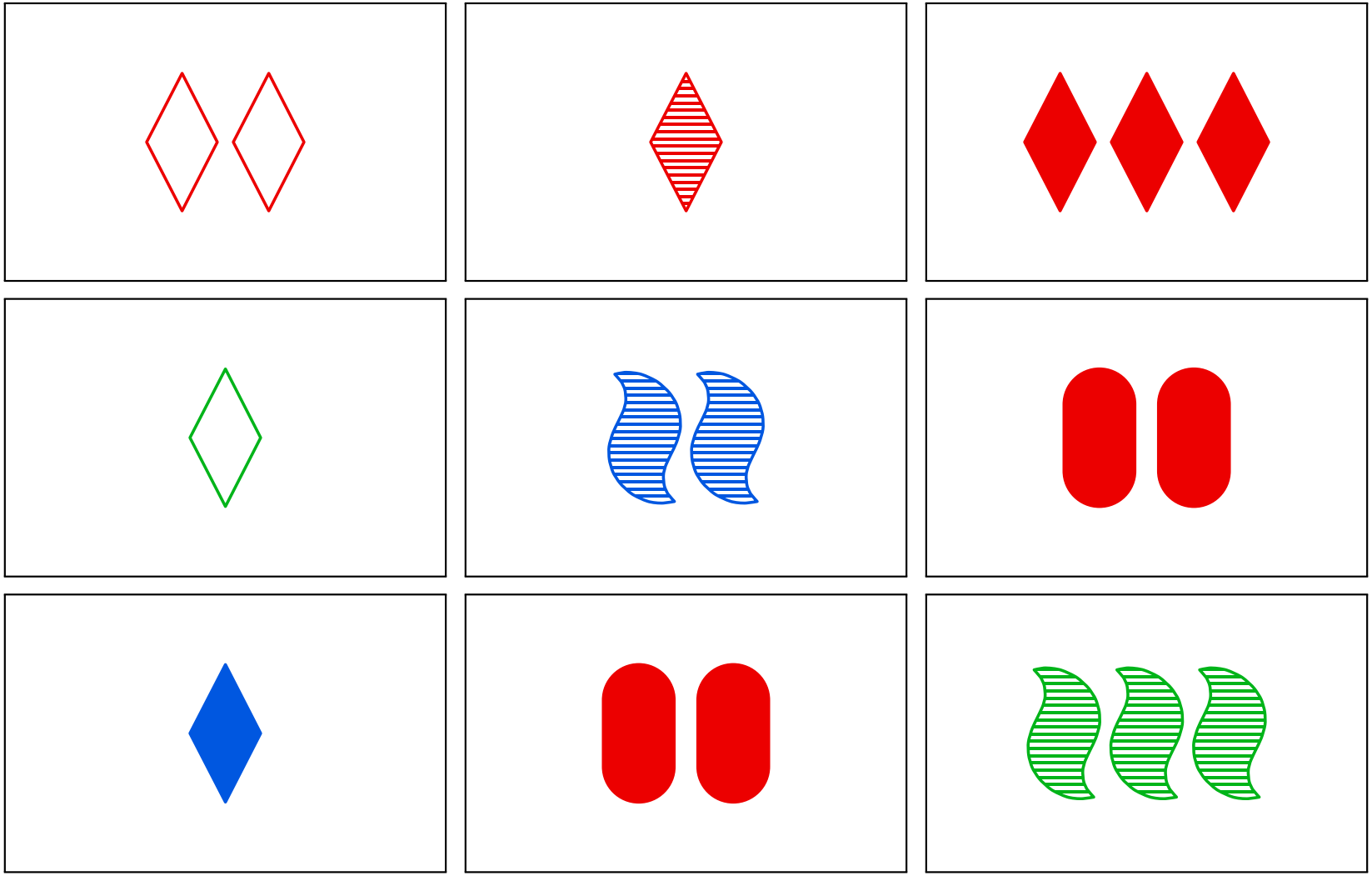

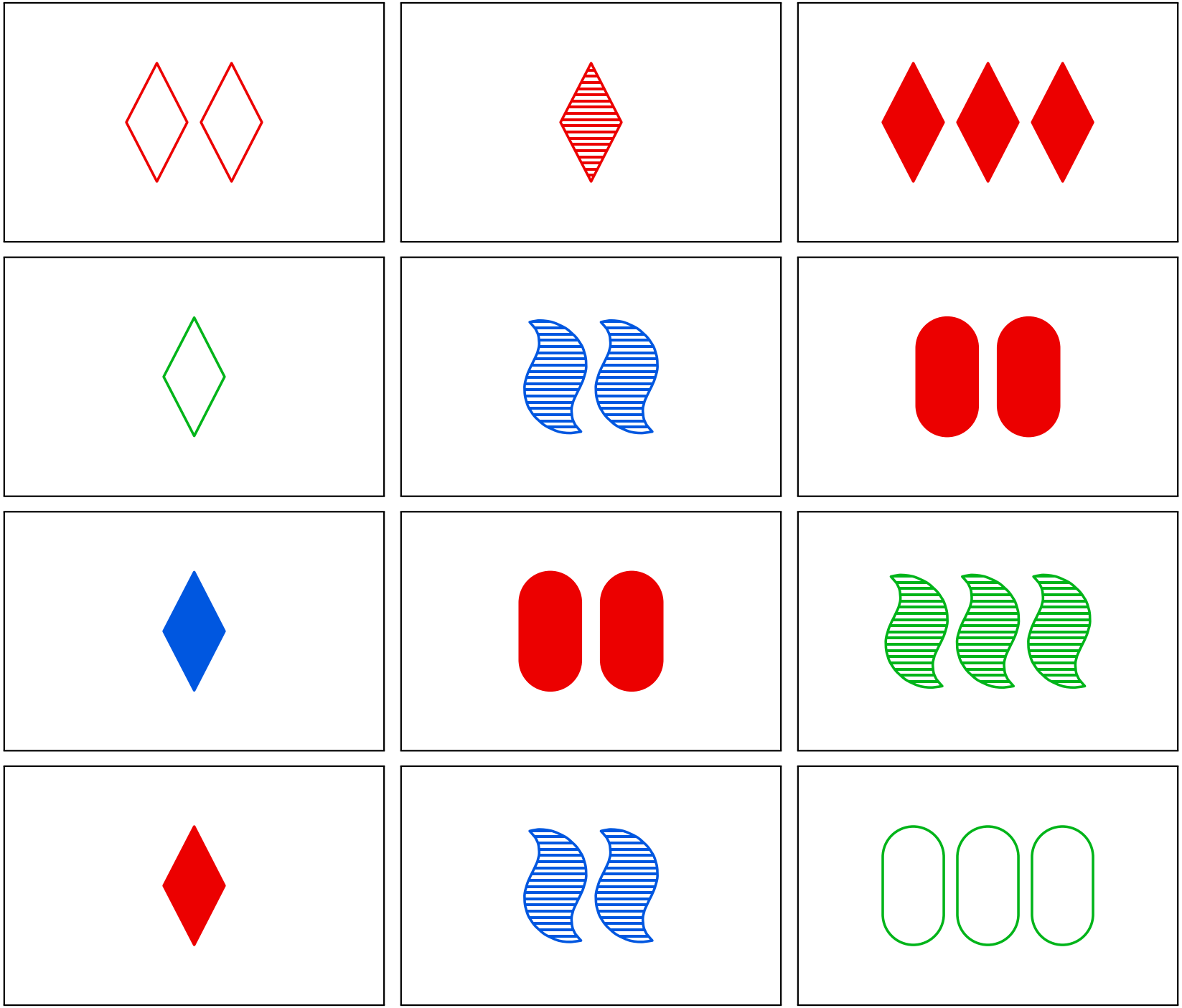

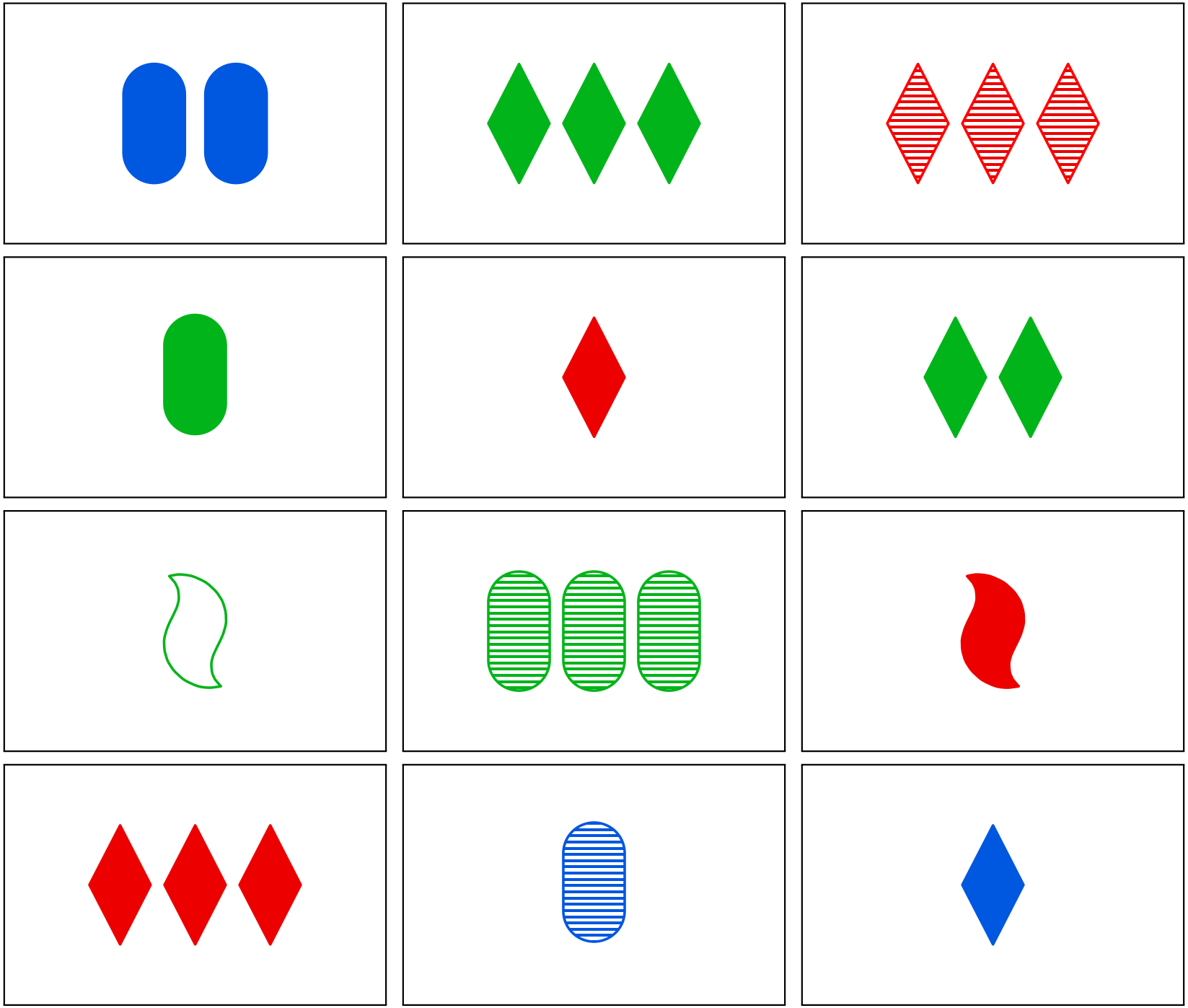

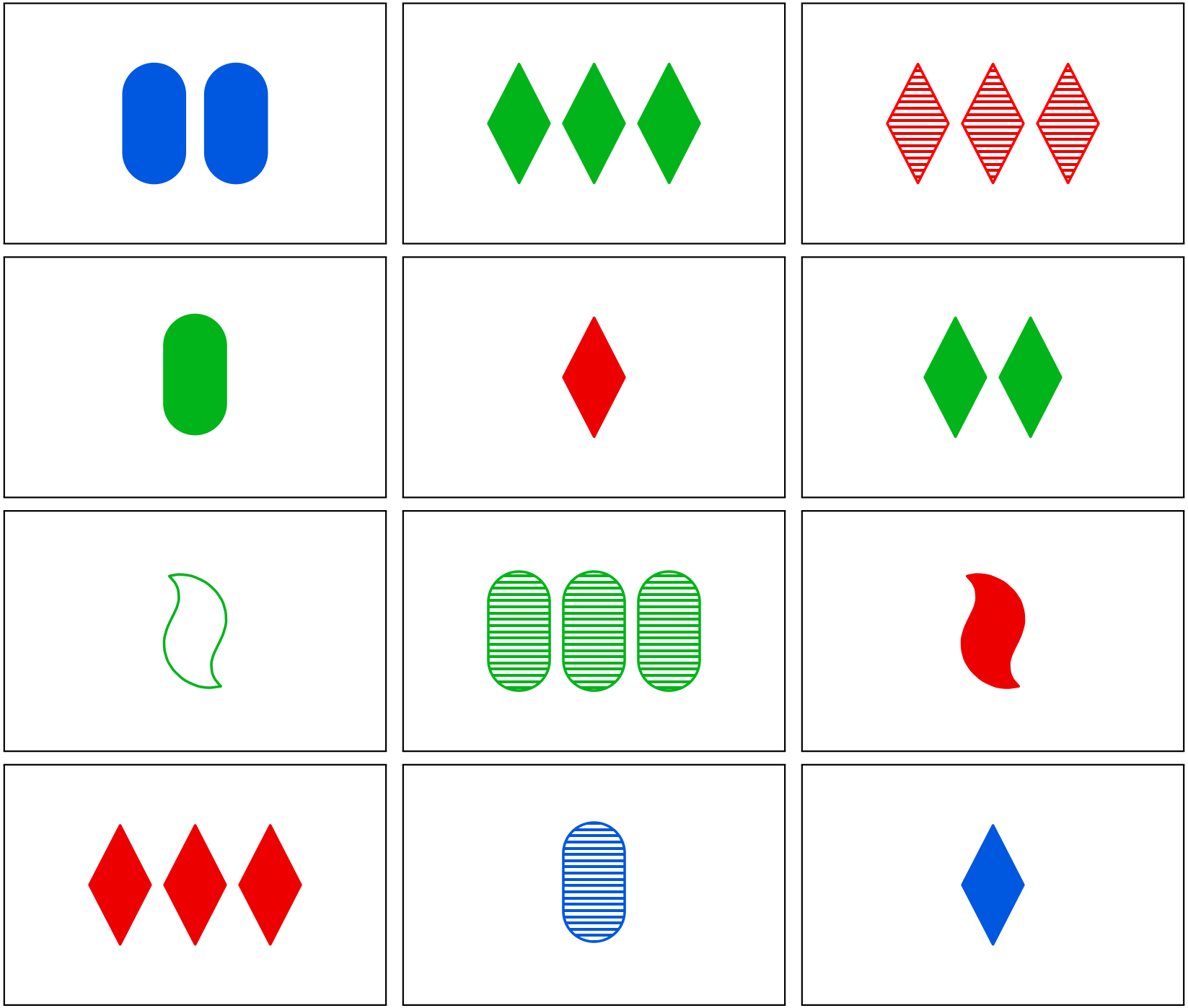

$[1, 2, 9], [1, 3, 7], [4, 9, 12], [5, 7, 11], [6, 7, 8], [6, 10, 12]$

Feladatok

1. feladat

Hány különböző SET van a pakliban?

2.

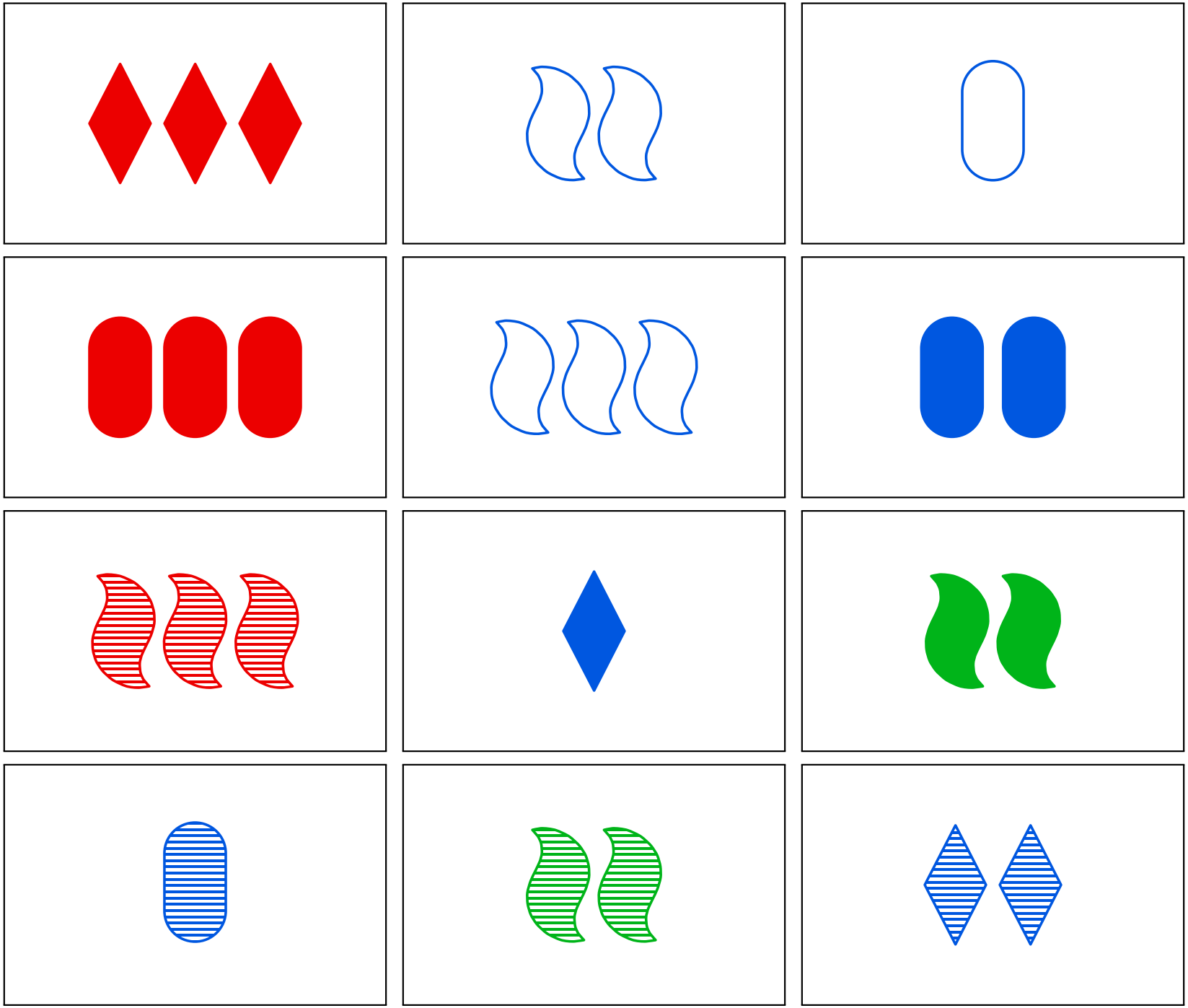

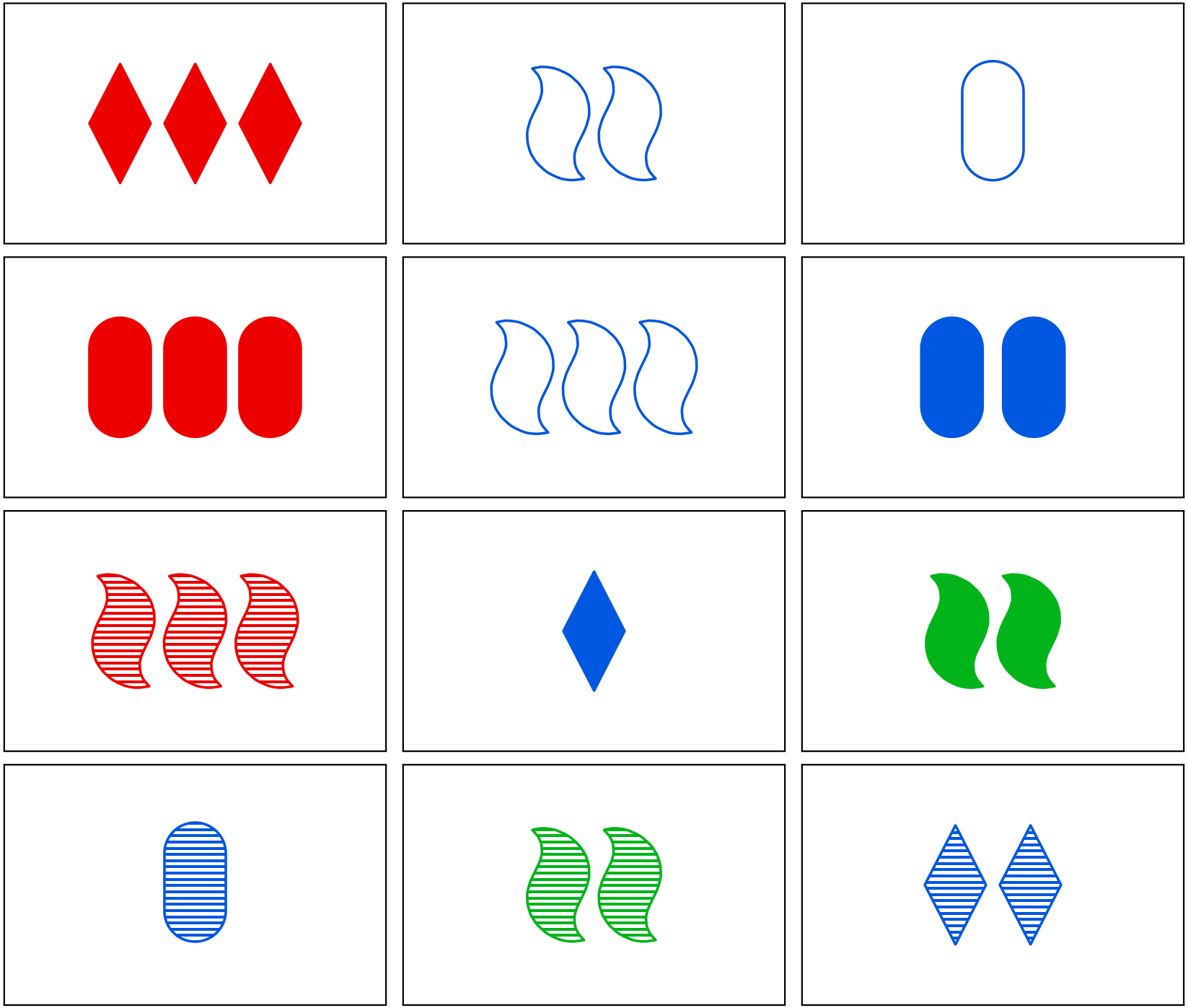

feladat

Egy adott kártya hány SET-ben szerepel?

$[1, 3, 11], [2, 6, 12], [4, 8, 9]$

Feladatok

3. feladat

Mennyi a valószínűsége, hogy 3 kártya SET-et alkot?

*4. feladat

Mennyi a valószínűsége, hogy 4 kártyában van SET?

5.

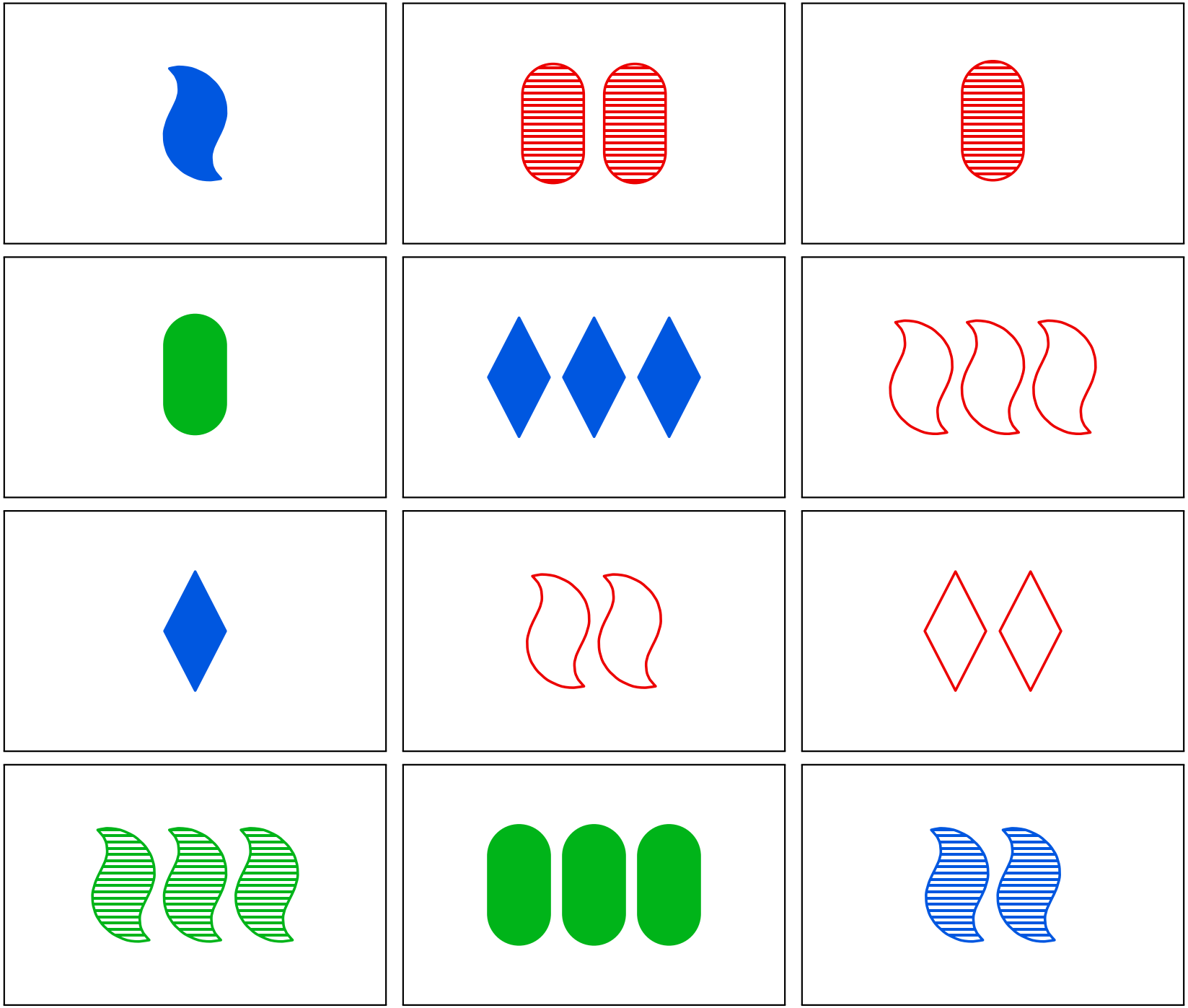

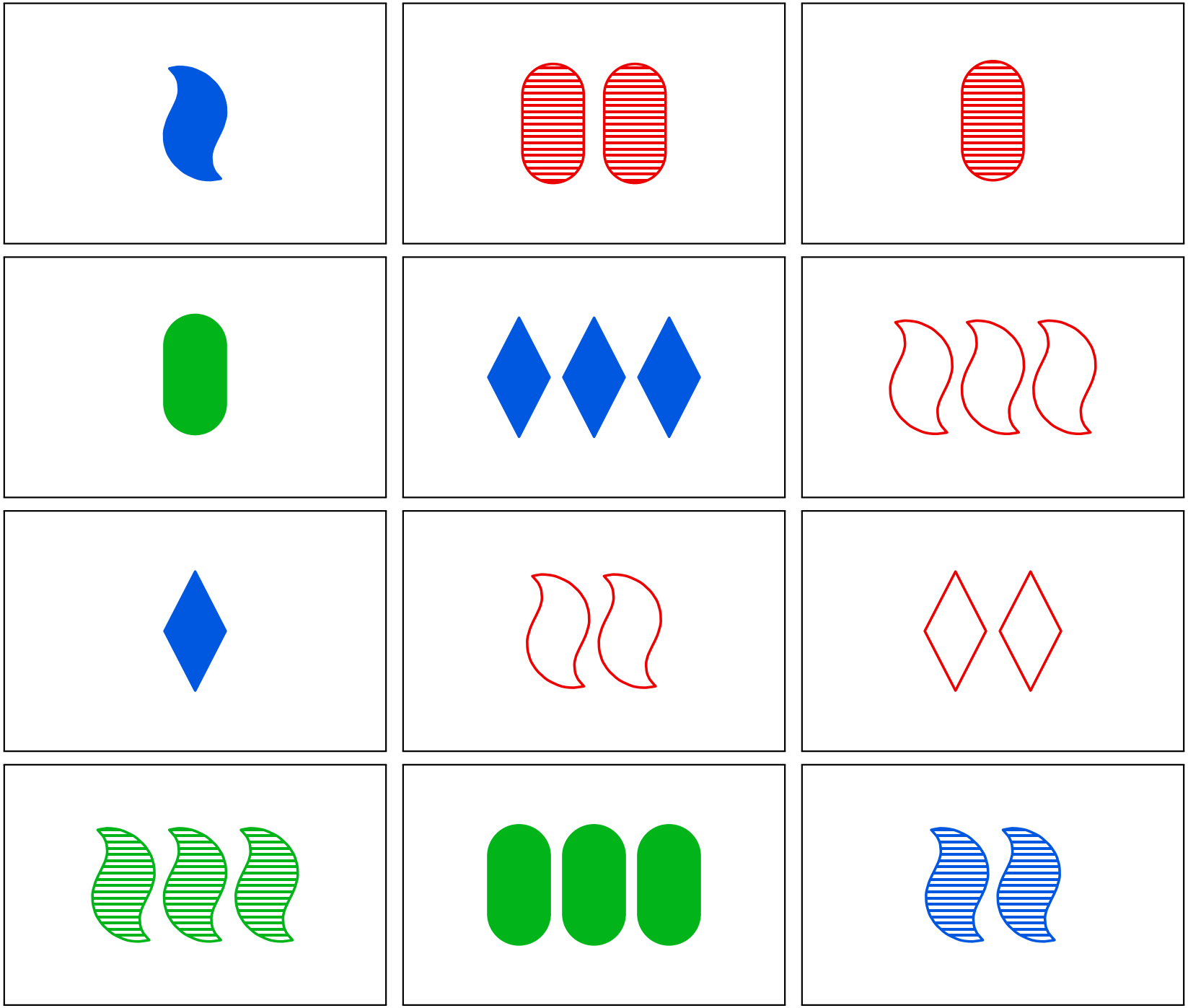

**feladat

Mennyi a valószínűsége, hogy 5 kártyában van SET?

$[1, 8, 10]$

Feladatok

6. feladat

Ha csak a kék ovális kártyákat használjuk, hány kártyát kell leraknom az asztalra, hogy biztos legyen köztük SET?

*7.

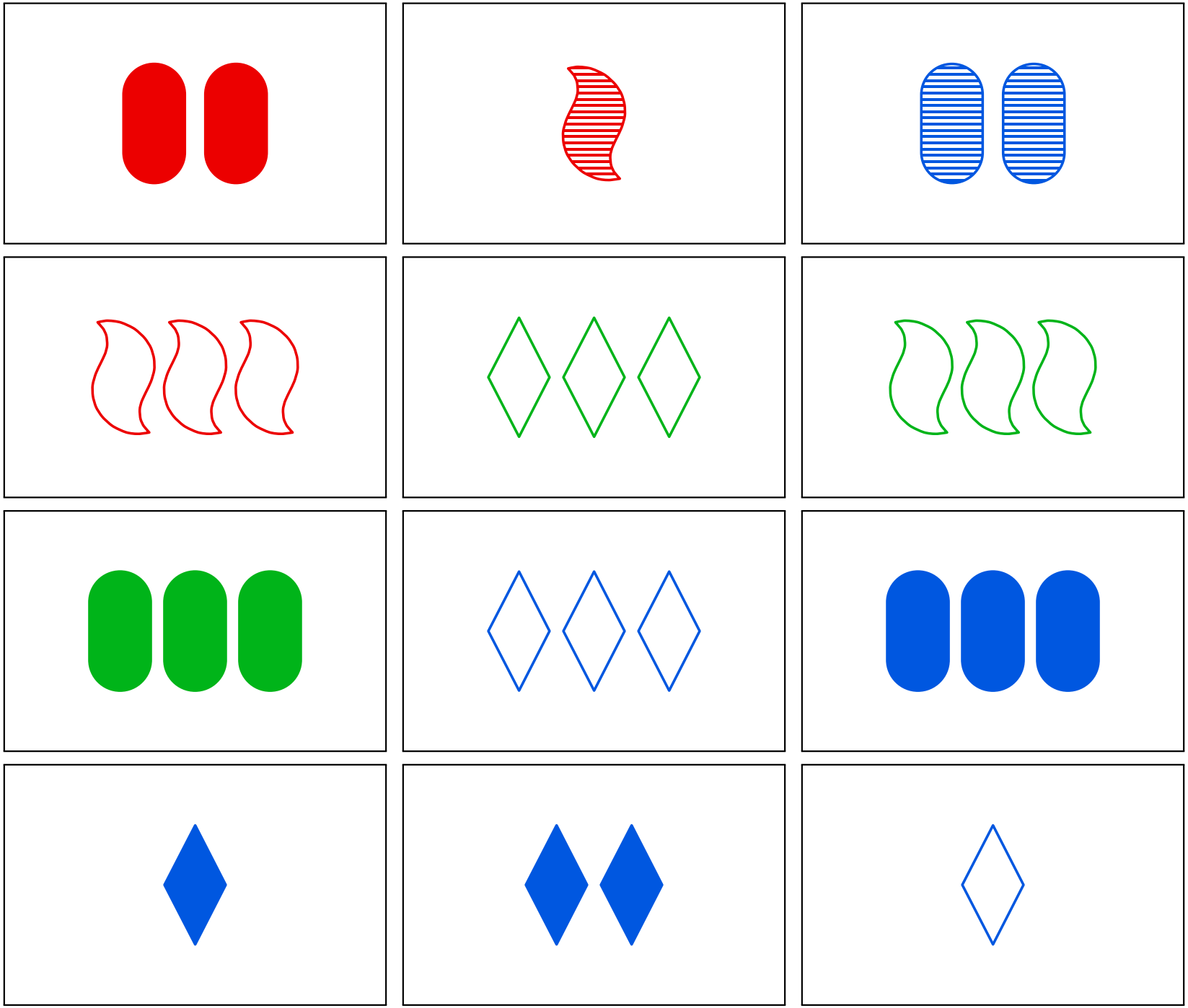

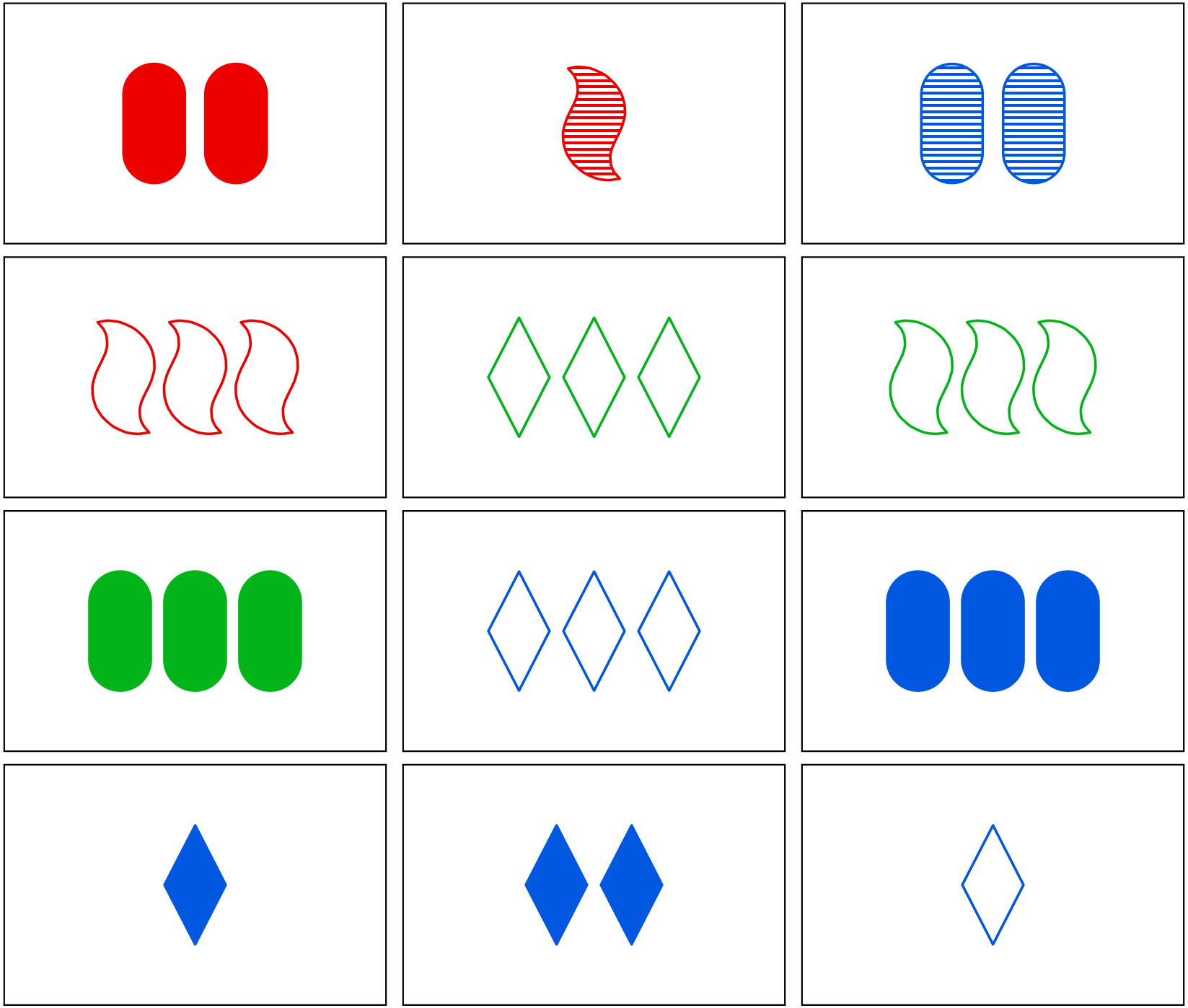

feladat

Ha csak a kék kártyákat használjuk, hány kártyát kell leraknom az asztalra, hogy biztos legyen köztük SET?

Nincs SET.

Tipp

Hány kártyát kell lerakni az asztalra, hogy biztos legyen köztük SET?

Tipp

Hány kártyát kell lerakni az asztalra, hogy biztos legyen köztük SET?

21

8.

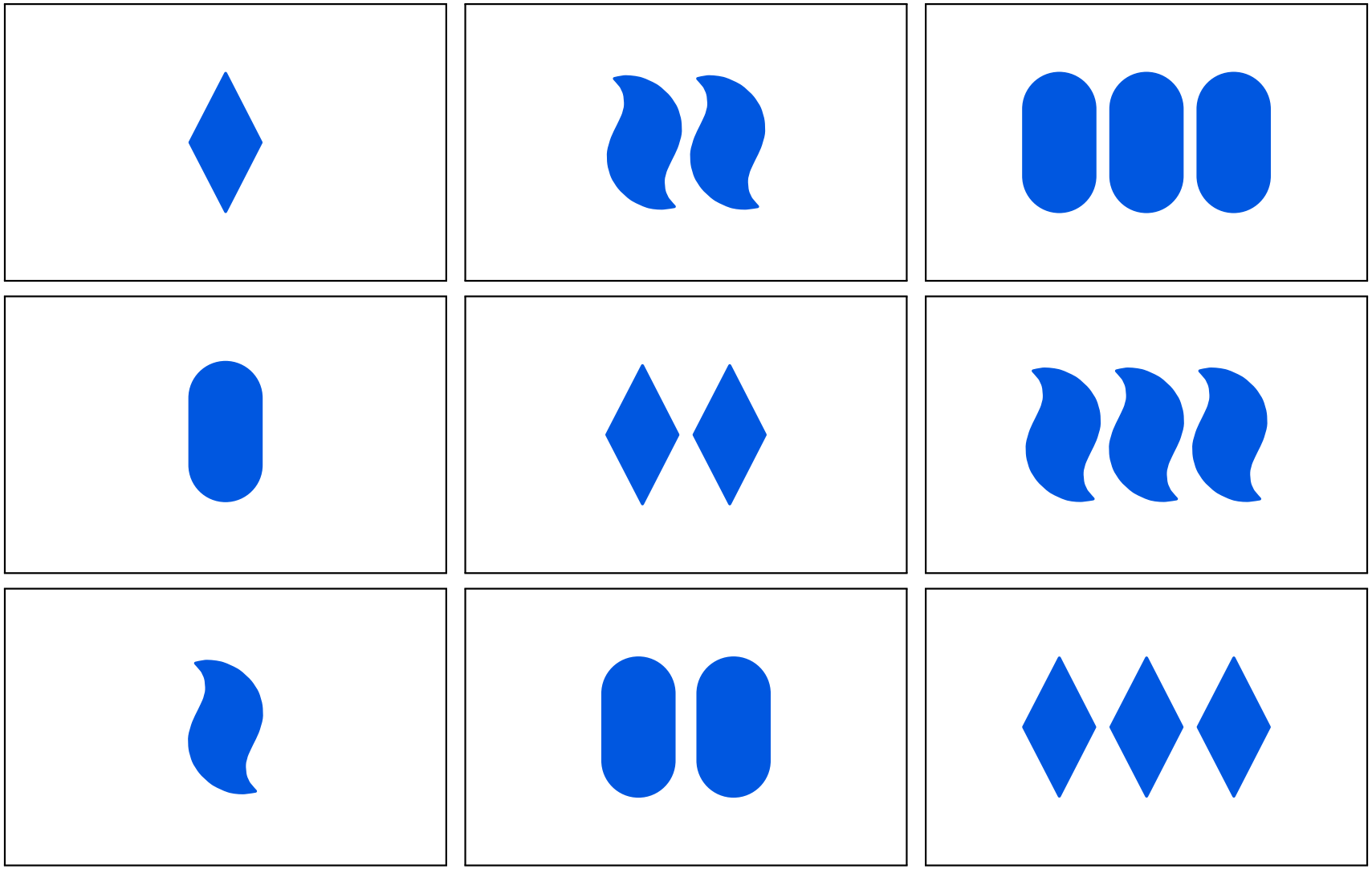

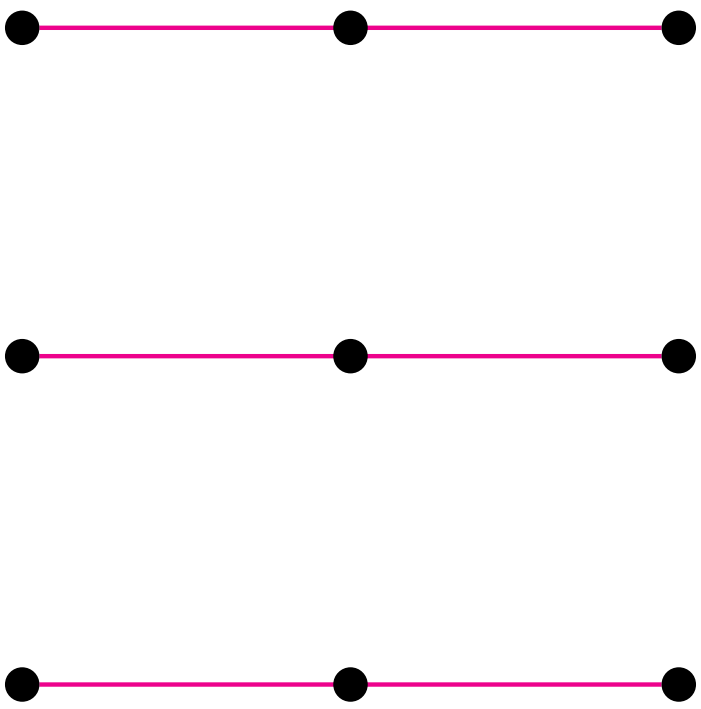

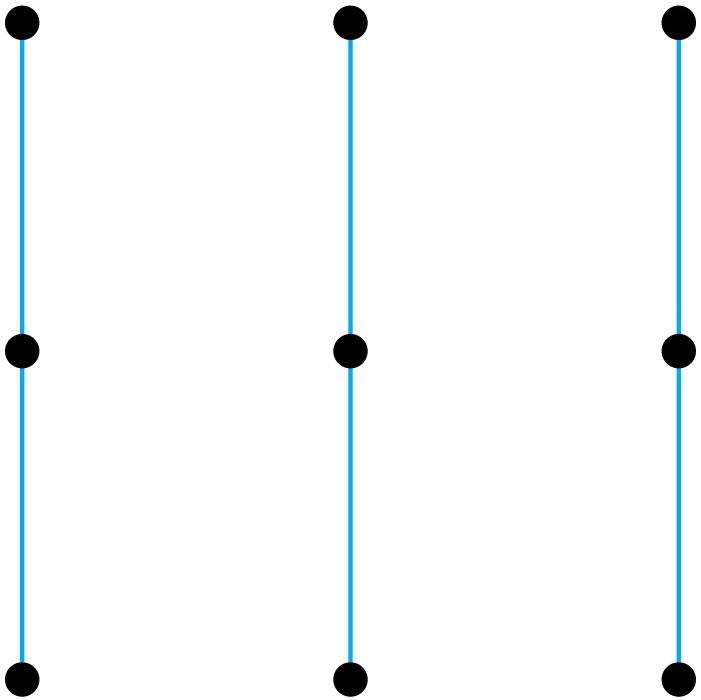

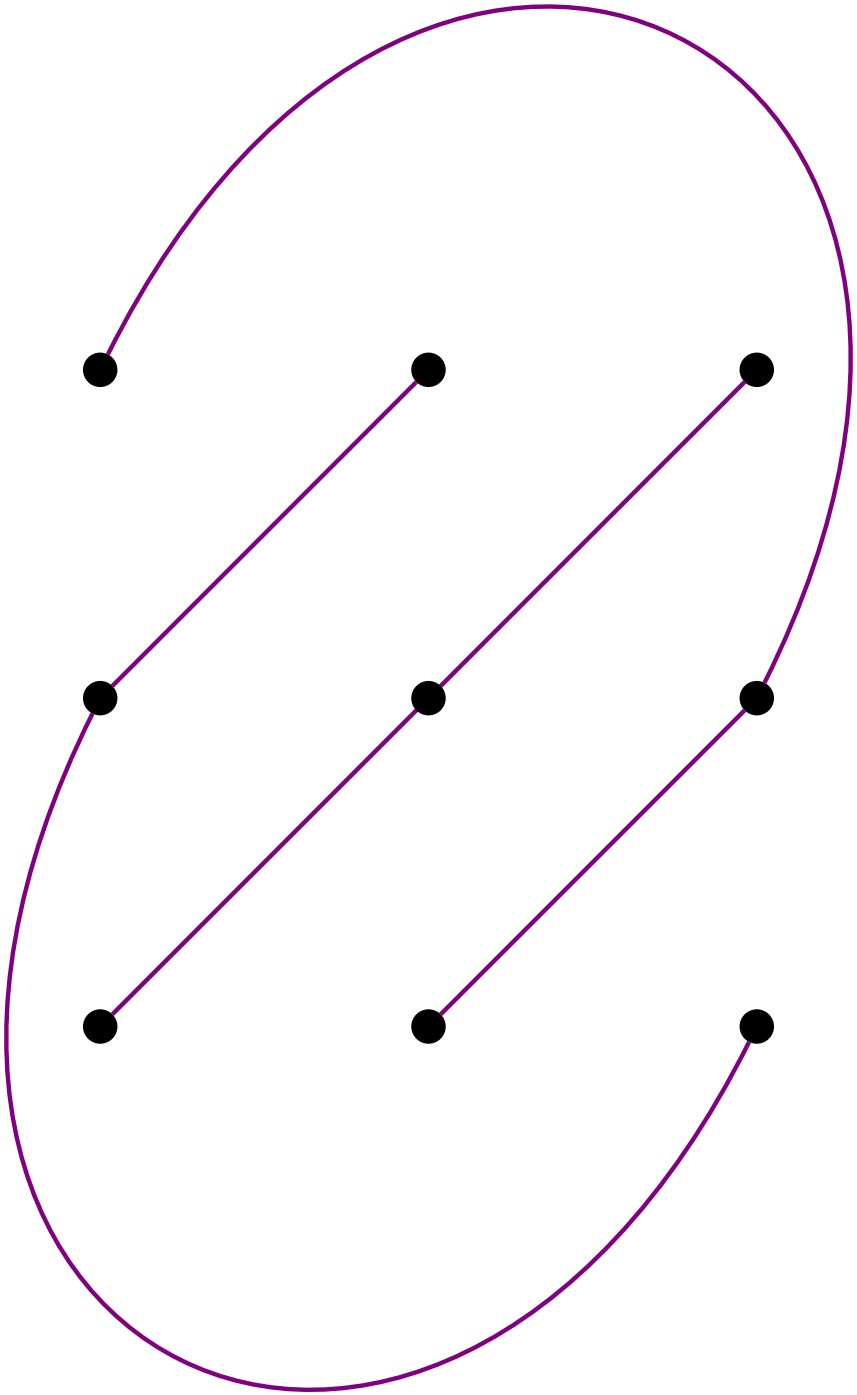

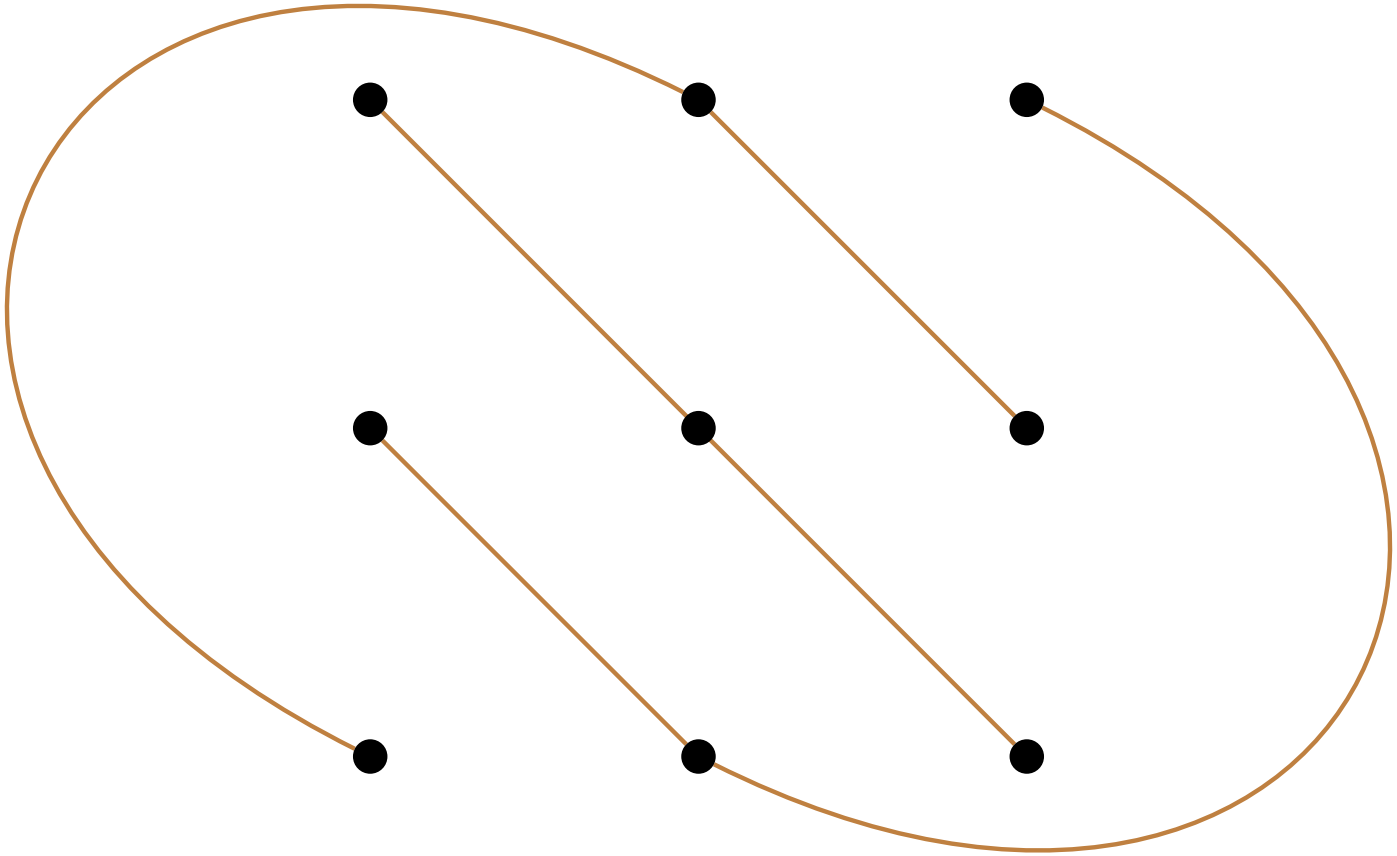

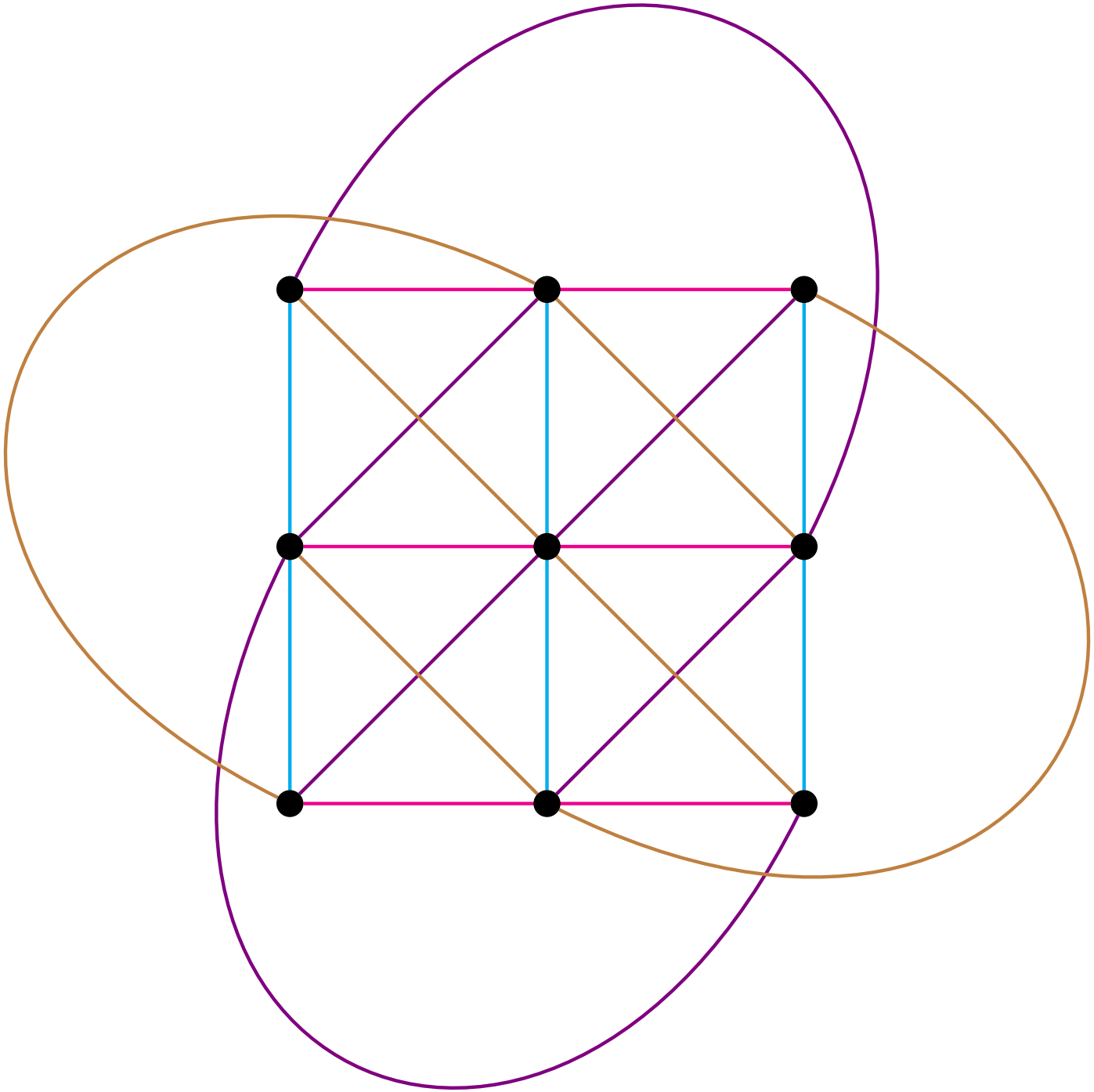

feladat

Hány SET van az ábrán?

Geometria

Attribútum	Lehetőségek		
Szám	1 (1)	2 (2)	3 (0)
Szín	piros (1)	zöld (2)	kék (0)
Minta	üres (1)	tele (2)	csíkos (0)
Alak	ellipszis (1)	rombusz (2)	hullám (0)

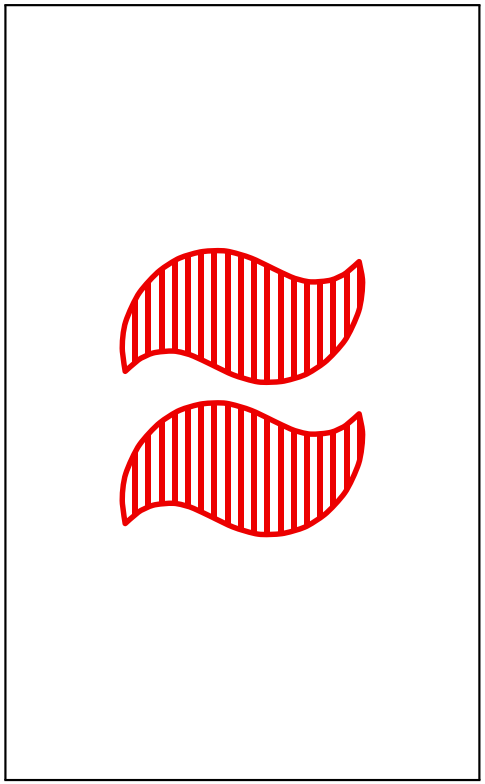

2huPc

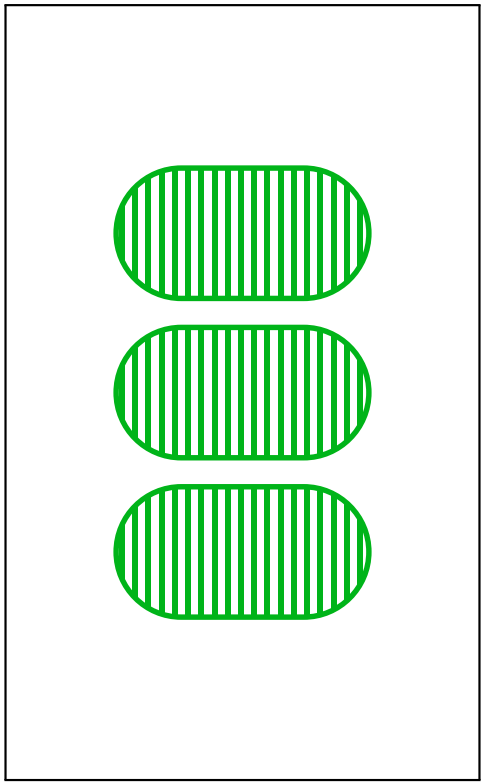

3ovZc

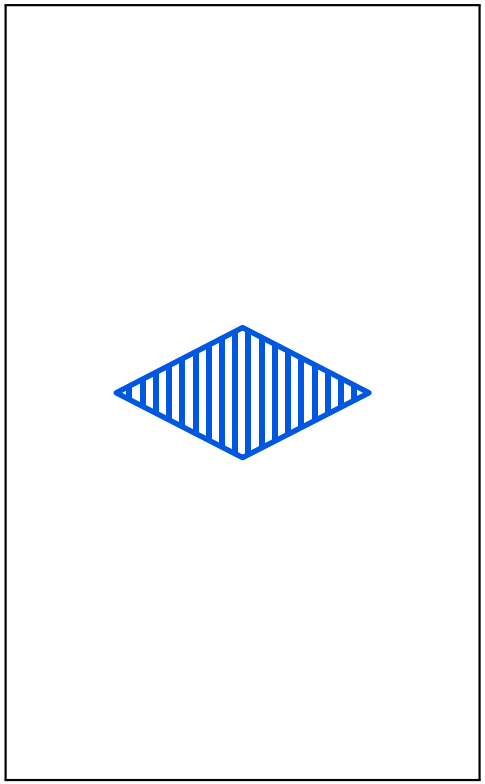

1roKc

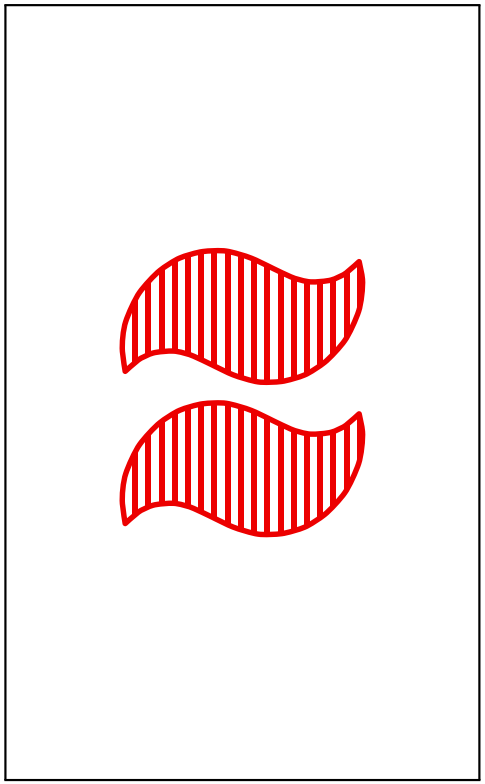

2huPc

$(2; 0; 1; 0)$

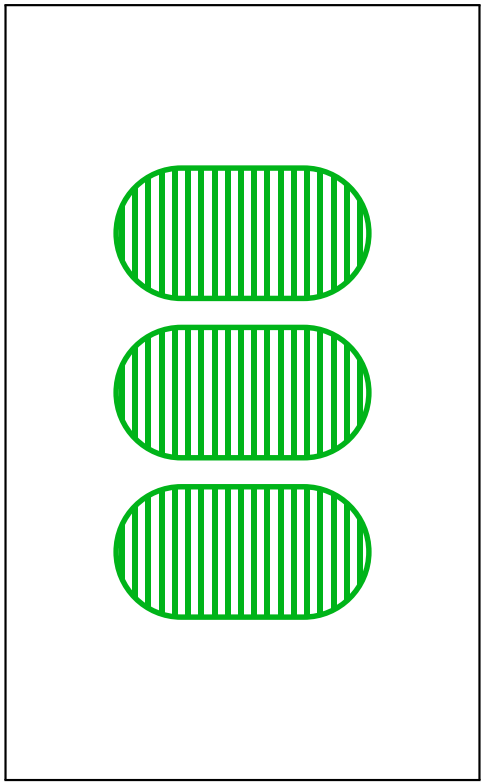

3ovZc

$(0; 1; 2; 0)$

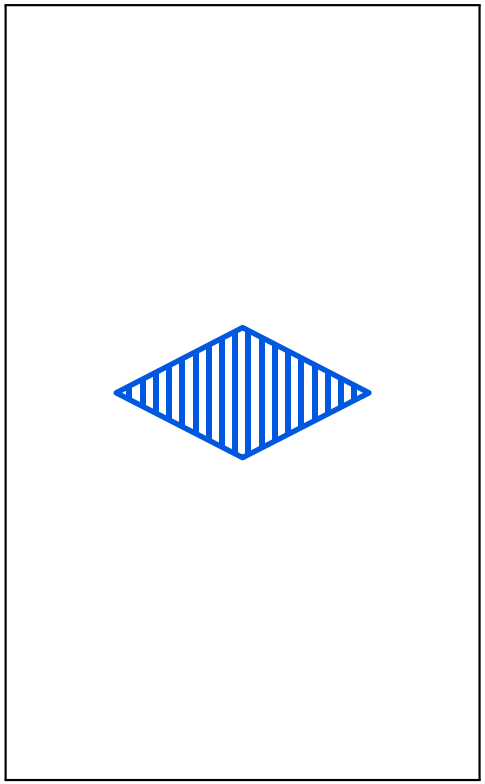

1roKc

$(1; 2; 0; 0)$

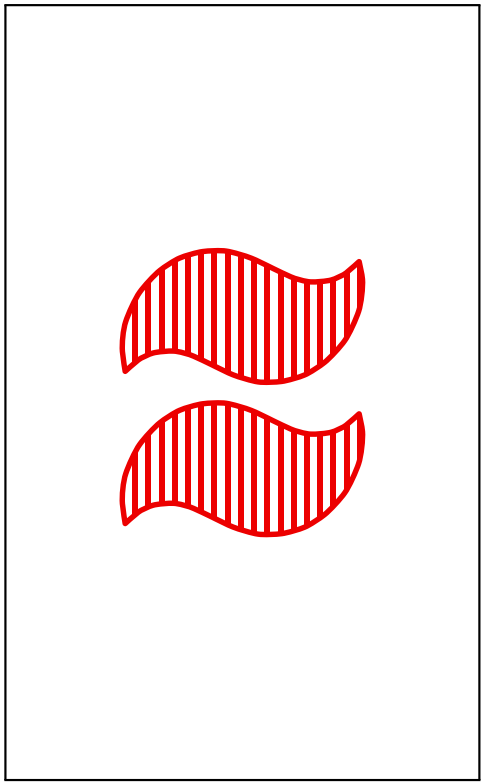

2huPc

$(2; 0; 1; 0)$

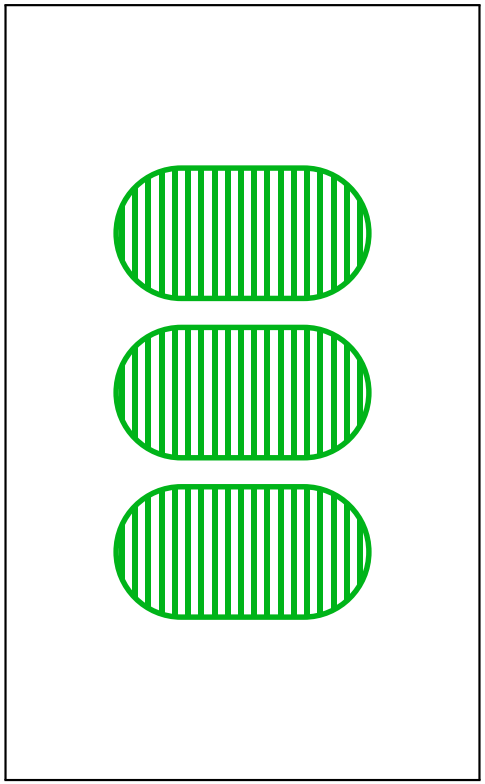

3ovZc

$(0; 1; 2; 0)$

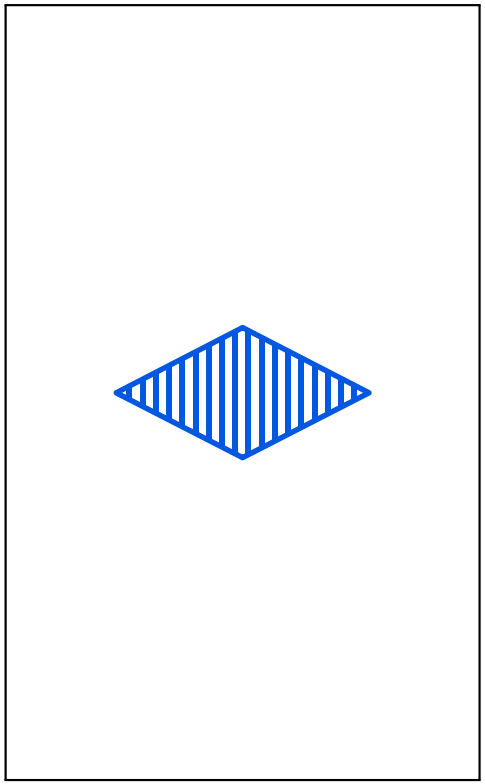

1roKc

$(1; 2; 0; 0)$

$$
\begin{array}{cccc}
 & 2 & 0 & 1 & 0 \\
 & 0 & 1 & 2 & 0 \\
+ & 1 & 2 & 0 & 0 \\
\hline
 & 3 & 3 & 3 & 0
\end{array}
$$

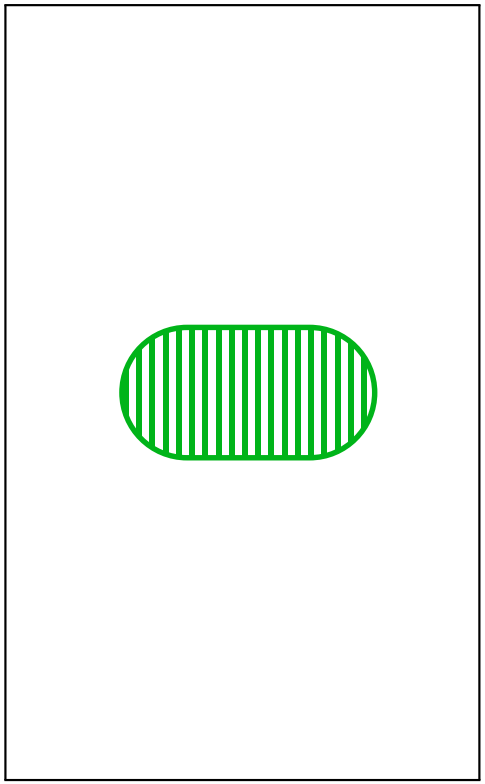

1ovZc

$(1; 1; 2; 0)$

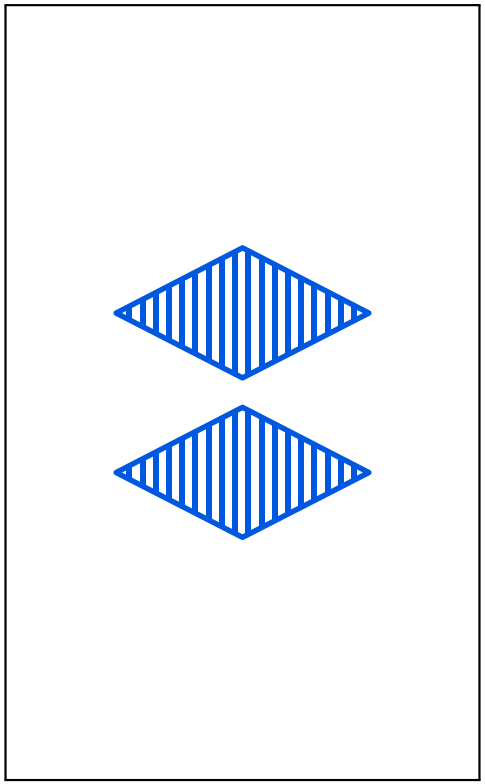

2roKc

$(2; 2; 0; 0)$

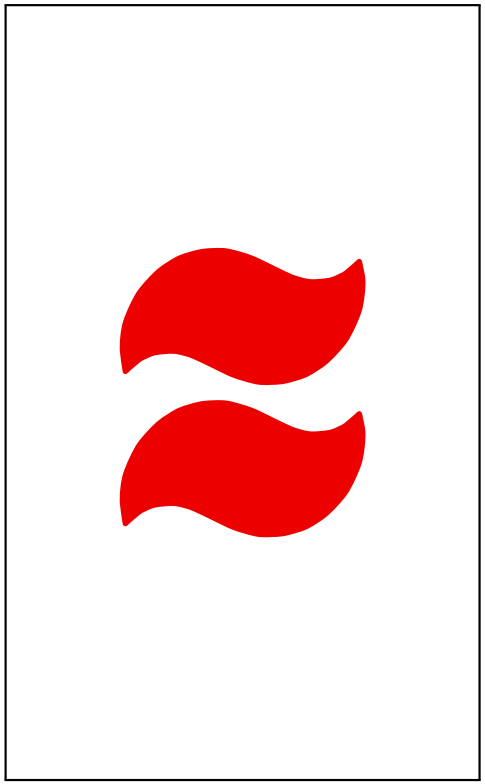

2huPt

$(2; 0; 1; 2)$

$$
\begin{array}{cccc}
1 & 1 & 2 & 0 \\
2 & 2 & 0 & 0 \\
+\ 2 & 0 & 1 & 2 \\
\hline
5 & 3 & 3 & 2
\end{array}
$$

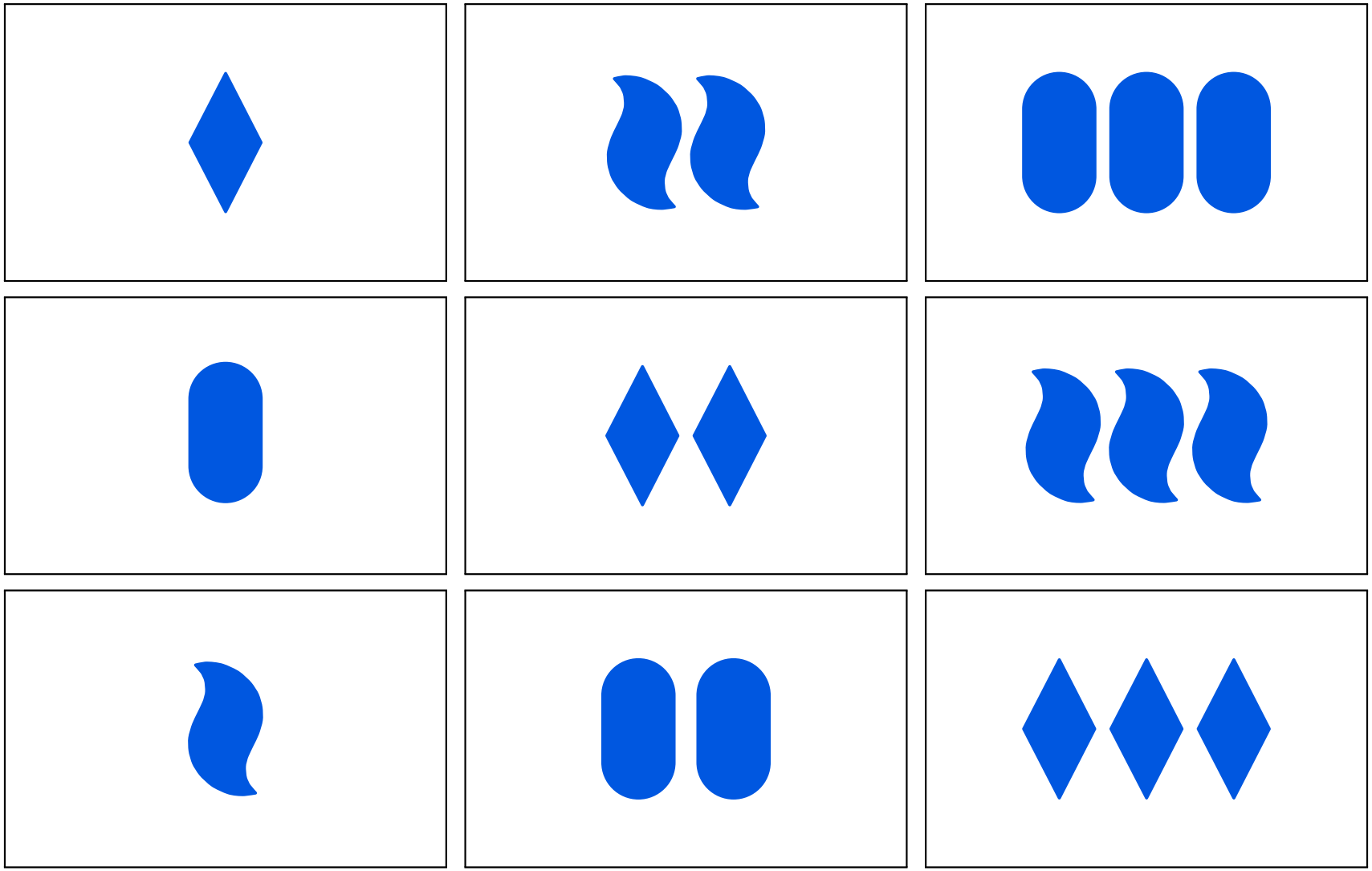

- Hány koordinátával jellemezhető az alábbi ábra?

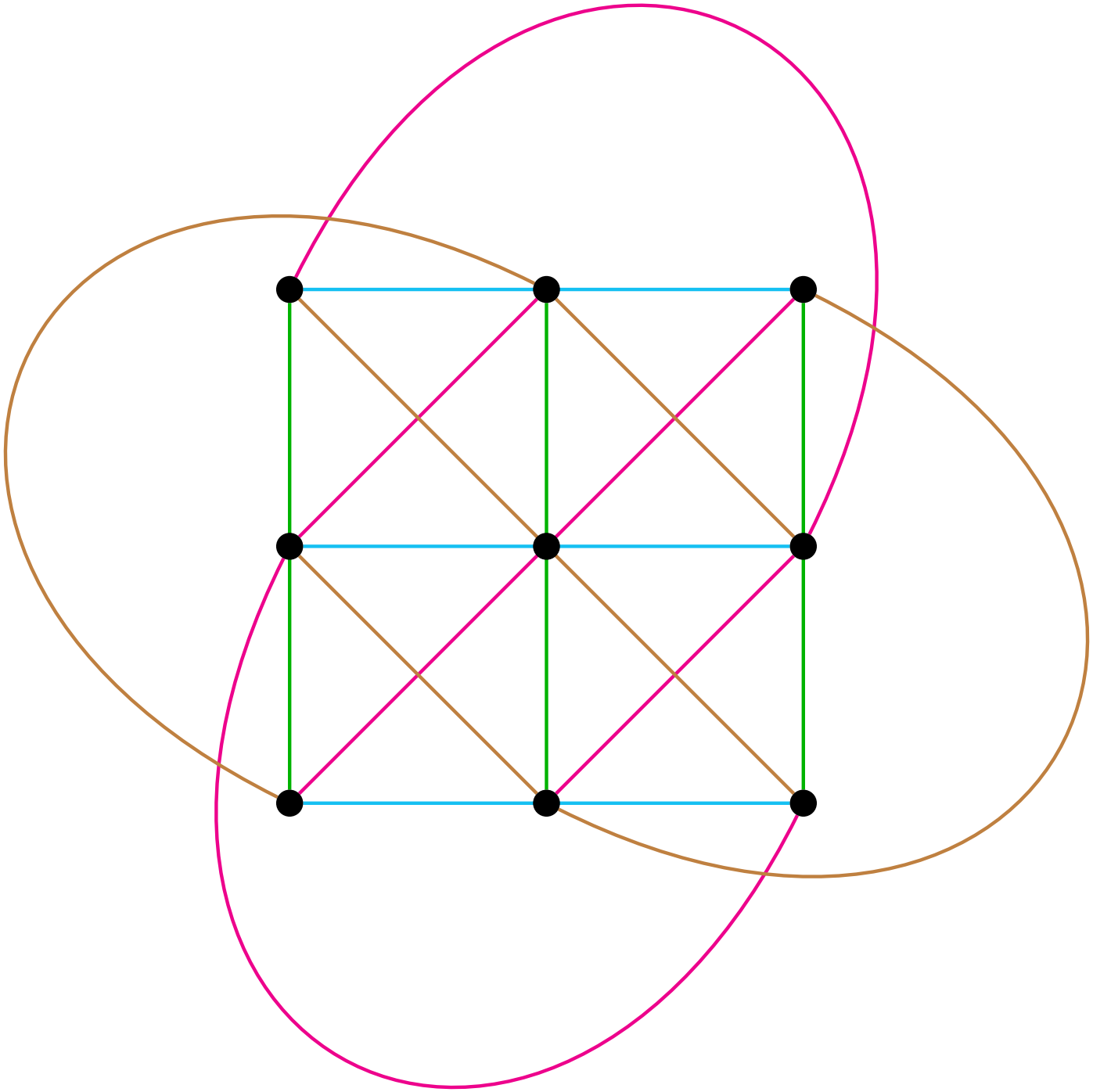

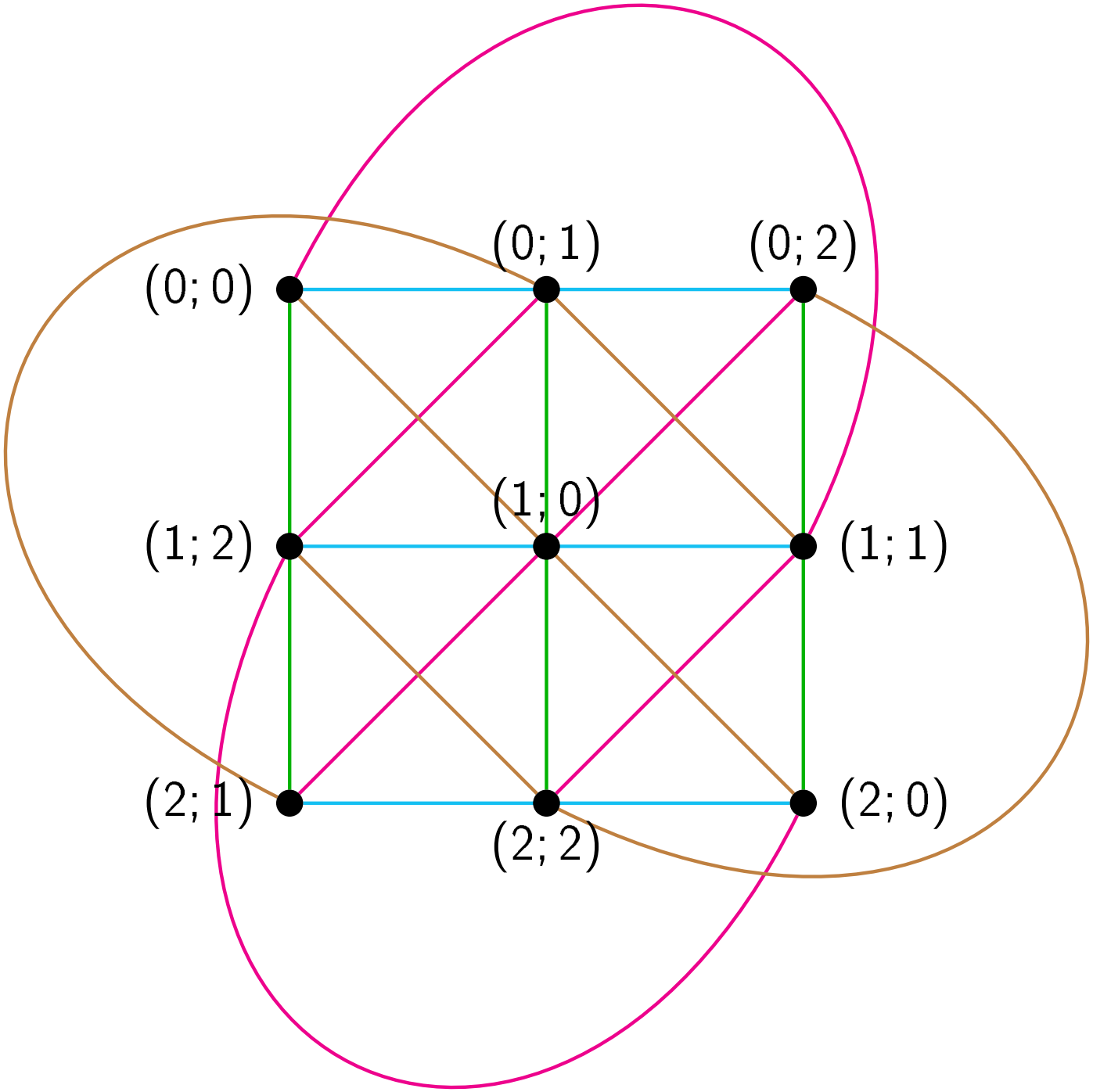

- Koordinátázzuk be a kártyákat úgy, hogy az egy SET-hez tartozók „összege” „nullvektor” legyen.

(0; 0)
(0; 1)
(0; 2)
(1; 2)
(1; 0)
(1; 1)
(2; 1)
(2; 2)
(2; 0)

Kérdés

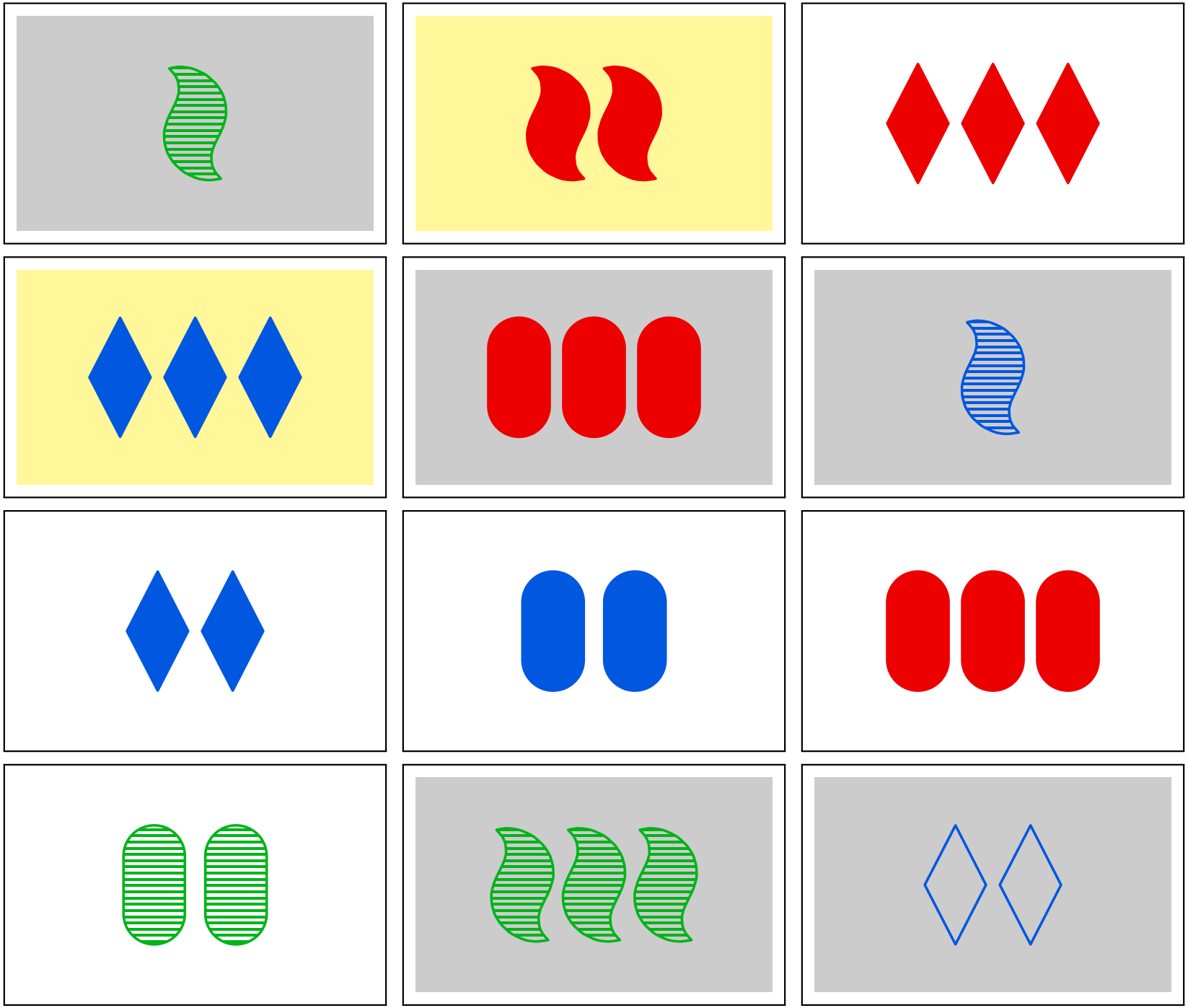

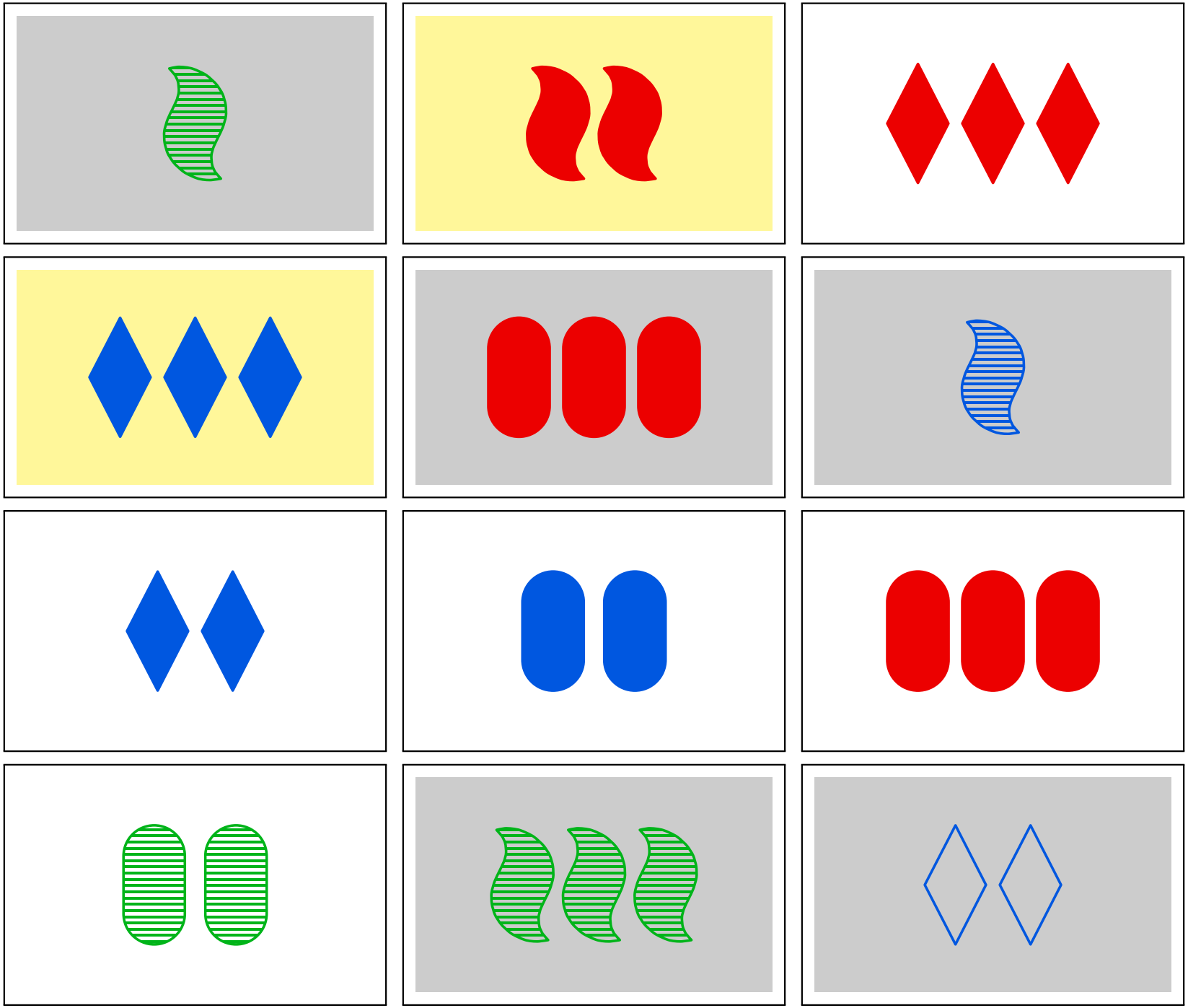

Mit jelent az, ha a 4 koordinátás SET helyett 5 koordinátás vektorokat használunk? Ez egy játszható játék marad?

$[1, 5, 12], \ [2, 10, 12]$